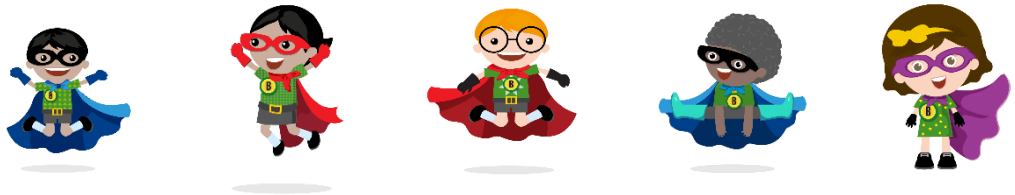

Daily Learning Task 11

Year 6

Maths:

Focus: Money

Can you solve multi-step money problems? Complete the questions.

Extra – Write your own money problems

Remember to visit Maths Flex

Your username is your 0092014AM (your initials) then your password is your unique 4 digits followed by your initials.

https://www.activelearnprimary.co.uk/login?e=-1&c=0#bugclub_contextual

English:

Text of the day: New Year

Complete the comprehension task.

Once done – create a glossary of words which you came across, in the text, which you did not understand.

Extra Tasks – Can you create a New Year's Eve diary entry that reflects on the best parts of 2020 and anything you would do differently, include your New Year's resolutions for 2021 (see 'A Time to Reflect' section on the reading comprehension for ideas of what to include)

Remember to visit Reading Plus

Your username is your first name and last name initial E.g. AnnaM and your password is your 4 digits

https://student.readingplus.com/seereader/api/sec/login

Other:

Focus: French

Think about the animal topic we have covered in class. Can you create a revision poster FULL of animal vocabulary?

You could even do this as a powerpoint if you wanted.

You may want to remind yourself of some animal words – use Google to help you!

Ongoing tasks:
Reading Plus (see link above) Maths Flex (see link above) TT Rockstars https://play.ttrockstars.com/auth/school/student Spelling Shed https://www.edshed.com/en-gb/login?return_url=https%3A%2F%2Fwww.spellingshed.com%2Fen-gb%2F
Useful links:
Joe Wicks exercise https://www.youtube.com/channel/UCAxW1XT0iEJo0TYlRfn6rYQ Purple Mash – Why not log on and play some games? https://www.purplemash.com/sch/beaumont Visit the YouTube link and watch some grammar videos – they are very catchy! https://www.youtube.com/channel/UCF3idoSaI6I-2bJcYtq4rvQ Relax your mind and body with some yoga! https://www.youtube.com/user/CosmicKidsYoga

KS2 Reasoning Test Practice Questions: Multi-step Money Problems

Pizzas are sold by a Pizzeria for the following prices:

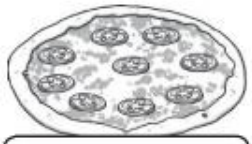

Medium Pizza
£7.99

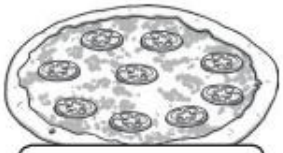

Large Pizza
£9.75

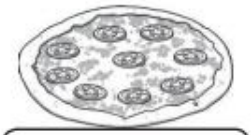

Small Pizza
£5.50

1. Four children buy one large and one medium pizza, sharing the cost equally. How much do they each pay? Give your answer as a whole amount.

2. Five children buy two large pizzas and one small pizza, sharing the cost equally. How much do they each pay?

3. Hamed has £15 to buy pizza. What are the different options of pizzas he can buy?

4. The Pizzeria has a special offer. Buy one large pizza or two medium pizzas and get a small pizza free. Krystian buys two large pizzas and two medium pizzas for a party. How many small pizzas does he get with the special offer, and how much does he save?

5. Eight children buy one large, one medium and three small pizzas. They share the cost equally. How much do they each pay?

6. Morgan has £20 and Lowri has £10. They buy one large and three small pizzas. They agree to share the cost in a ratio of 2:1. How much will they each pay?

Morgan: _____ **Lowri:** _____

7. The Pizzeria runs a "Happy Hour", where the large pizzas are sold at $\frac{1}{3}$ off. How much would be saved by buying a large pizza in the "Happy Hour", rather than a medium pizza?

8. A teacher buys some large pizzas for a class party. There are 30 children in the class. Each child contributes £2 towards the pizzas. How many large pizzas can the teacher buy and how much money will be left?

9. A football team have an end of season celebration. They have £95 to buy pizza. If the larger pizzas are better value, what is the best way to spend the money?

10. The relative sizes of the pizzas are 3:2:1, so a large pizza is 3 times as big as a small pizza, and a medium pizza is twice as big as a small pizza. What is the most expensive way of buying the equivalent of a large pizza?

New Year

The New Year begins at midnight when 31st December ends and 1st January begins. It is often seen as a momentous occasion where people say goodbye to the past year and welcome in the new year.

But how did this changing of the year come about and how is it celebrated?

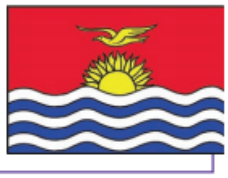

Due to the time differences around the world, the first country to welcome in the New Year is Kiribati, which is located in the Line Islands in the Pacific Ocean.

The Gregorian Calendar

The calendar was changed in October 1582 by Pope Gregory XIII, hence the name. Before this calendar was introduced, the Julian Calendar was used. The Pope made these changes so that Easter could be celebrated at the time of year it used to be celebrated by the early Church years before.

1st January is recognised as the day to commemorate the saints. Other countries and religions celebrate the start of the New Year on different days of the year.

New Year's Eve is also known as Old Year's Day or Saint Sylvester's Day.

New Year in Mexico

Mexicans celebrate the New Year by eating a grape with each of the 12 chimes of midnight, whilst making a wish with each chime. Their homes are decorated red, yellow, green and white to symbolise hopes for the coming year.

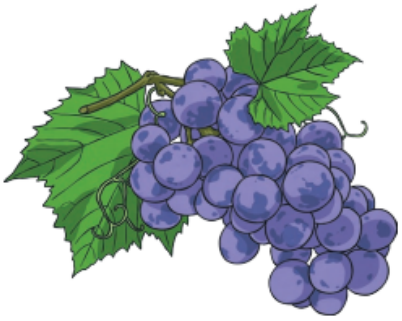

Mexican sweetbread is baked with a charm or a coin inside. The recipient of the coin or charm is said to be blessed with good luck.

Another tradition is to write down all the bad or unhappy things that happened to you during the year, and then throw the list into the fire. This symbolises the removal of all negative energy.

New Year in the United States

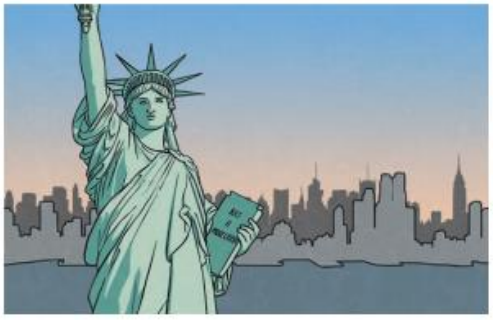

In the USA, it has become a tradition to watch the famous New Year Ball Drop in Times Square, New York. This tradition has been held since 1907 and is now replicated in other countries.

Central Park, also in New York, hosts a Midnight Run, which ends with a huge firework display.

New Year in Europe

In Europe, most people celebrate New Year with friends and family, throwing parties or going to pubs and bars. Often fireworks, games and a special meal are part of the celebrations too.

New Year in Scotland

In Scotland, New Year's Eve is called Hogmanay. People visit one another's houses and take gifts, traditionally a coin, bread, salt, coal and whisky. These represent prosperity, food, flavour, warmth and good cheer. In the Scottish capital, Edinburgh, the celebration is focused on a major street party along Princes Street. The cannon is fired at Edinburgh Castle at the stroke of midnight, followed by a large fireworks display.

> In Brazil, New Year marks the beginning of the summer holidays. There are live concerts, a spectacular fireworks display and millions of revellers on Rio de Janeiro's beach, Copacabana.

A Time to Reflect

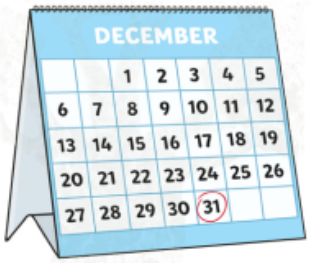

New Year is seen as a time to reflect on the past year and look forward to the new one. It is often a time when people make New Year Resolutions, which give people the chance to resolve to make changes in their lives. Adults might decide to change their jobs or move house, and children might resolve to do their homework, help more around the house or join a club.

Questions

1. Why is the calendar known as the Gregorian calendar?

_____

2. Which country welcomes the New Year first? Tick **one.**

   - ○ Brazil
   - ○ Kiribati
   - ○ The United States of America
   - ○ Mexico

3. Give another name that is used for New Year's Eve.

_____

4. Explain one of the traditions that Mexicans may carry out at New Year and give the reason.

_____

_____

_____

5. 'The recipient of the coin or charm is said to be blessed with good luck.'
   What does the word 'recipient' mean in this sentence?

_____

6. Match the country to the New Year celebration.

Brazil	Sweetbread is baked with a coin or charm inside.
Scotland	Millions of revellers go to the beach.
Mexico	People visit other people's houses with gifts, such as a coin, bread, salt, coal and whisky.

7. Why do you think fireworks have become popular to use in New Year's celebrations?

_____

_____

_____

8. Why do you think people choose to make New Year's Resolutions?

_____

_____

_____